INDIAN SCHOOL AL WADI AL KABIR

DEPARTMENT OF MATHEMATICS (2023-2024)

TOPIC: MEASUREMENTS **RECALL WORKSHEET**

RESOURCE PERSON: MS. JYOTI SINGH

NAME: _____CLASS: III SEC: _____ DATE: _____

I. Read the instructions and do as directed.

1. **Billu doesn't know how to measure the length of an object using a ruler. Observe the reading shown by the rulers' pictures below and help Billu write the length of each object in the space provided.**

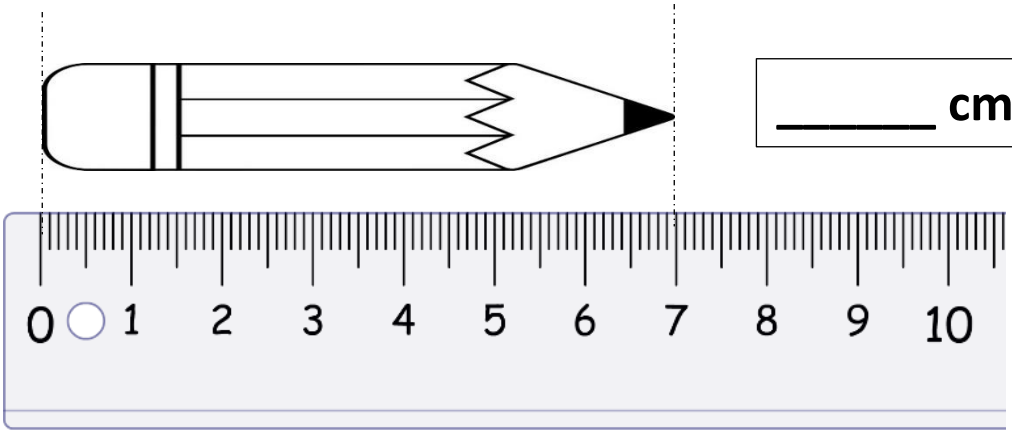

_____ cm

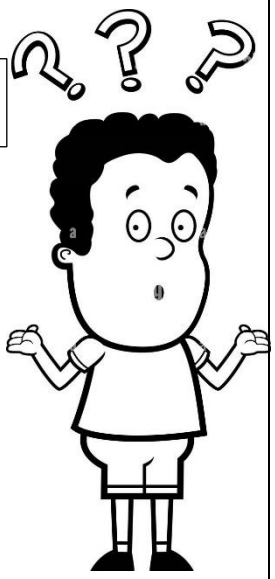

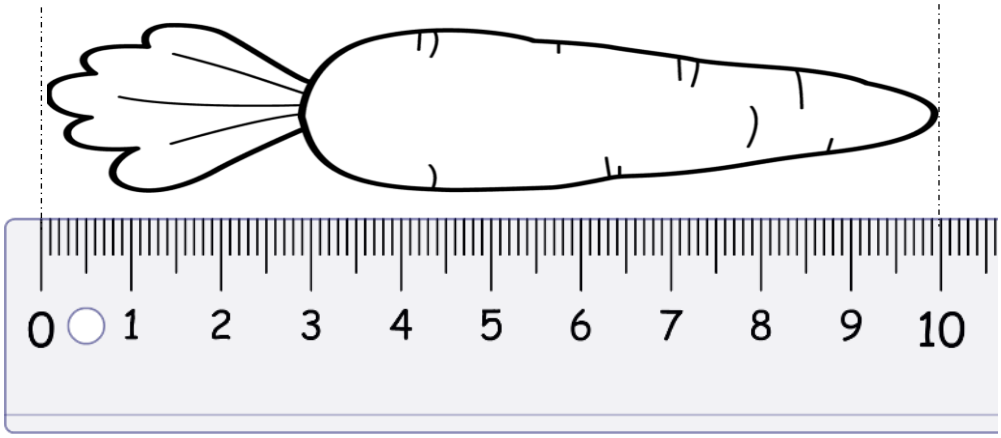

_____ cm

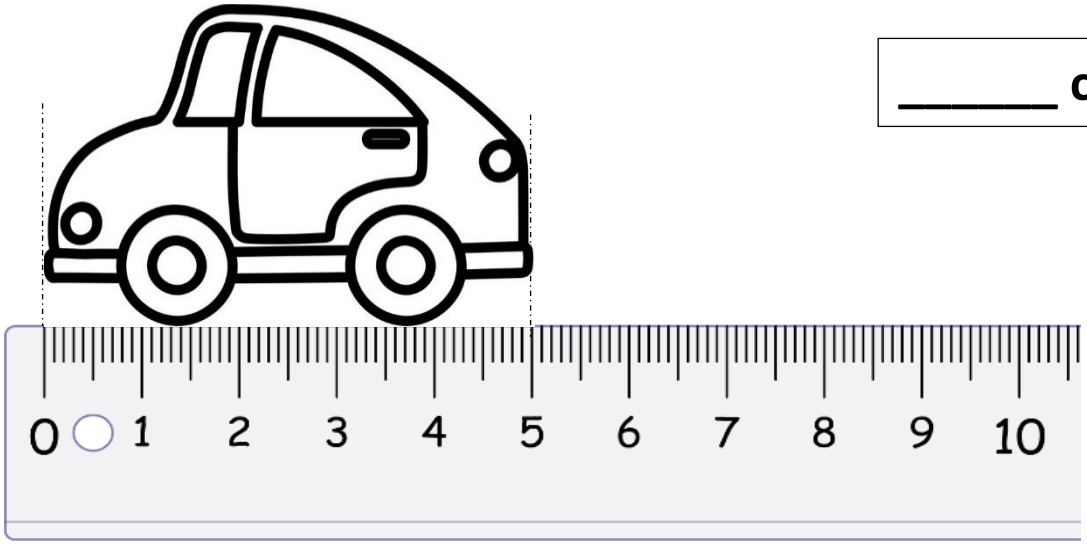

_____ cm

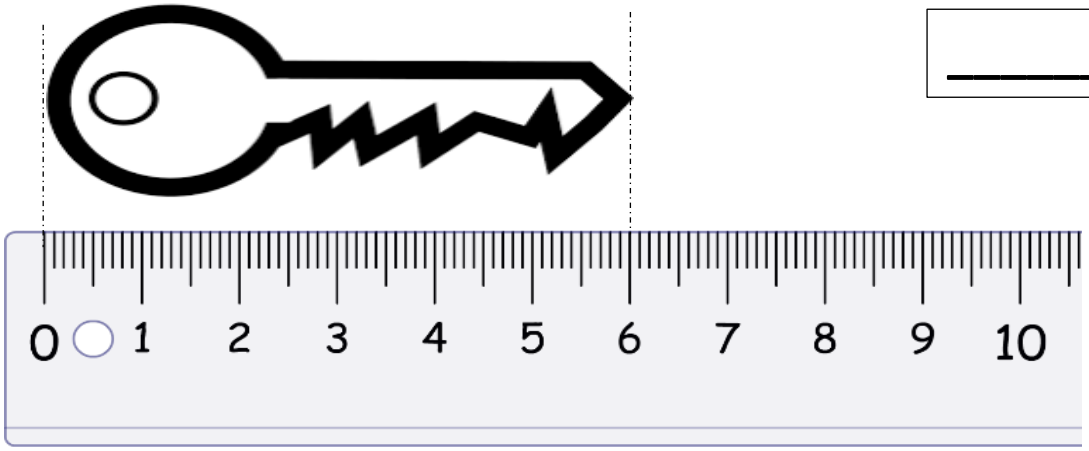

_____ cm

II)

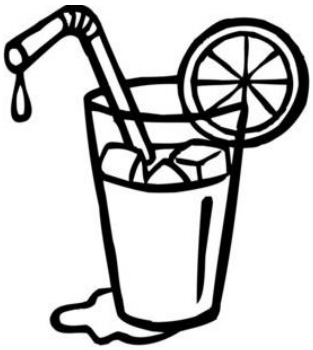

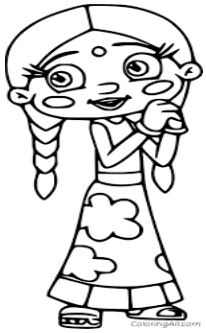

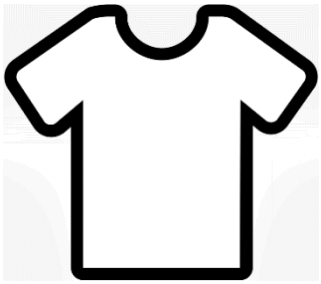

Observe the pictures given below and Tick (√) the most appropriate unit.

Capacity of juice: 250__ litre/ millilitre	**Chutaki's weight: 35___ Kilogram/gram**	**Length of the T-shirt: 50__ Centimetre/metre**